NVR Nets of Cubes – Sample Questions

Which cube can be made from the net on the left? Circle your answers.

Example:

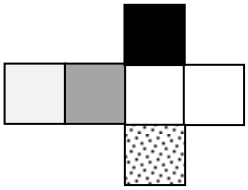

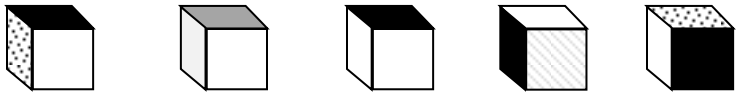

A B C D E

1.

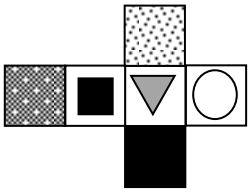

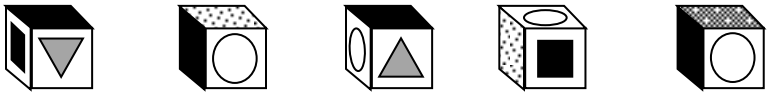

A B C D E

2.

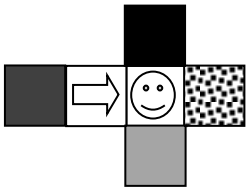

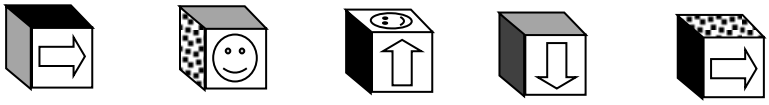

A B C D E

3.

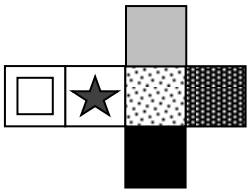

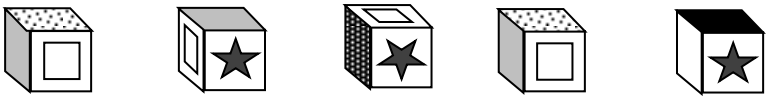

A B C D E

© Flying Start Tuition Ltd 2016

NVR Nets of Cubes – Sample Questions

Which net forms the cube on the left? Circle your answers.

Example:

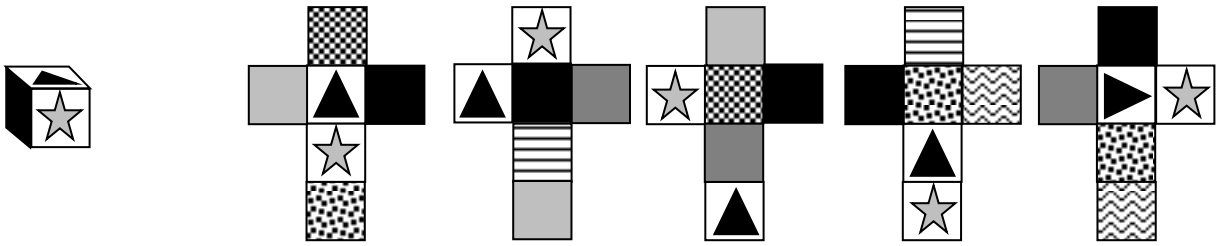

A B C D E

4.

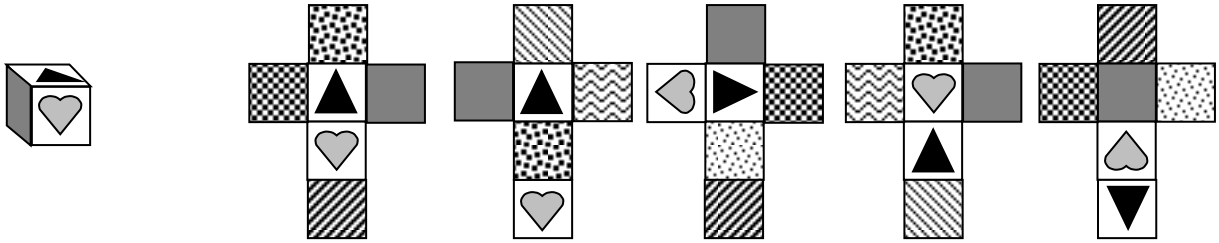

A B C D E

5.

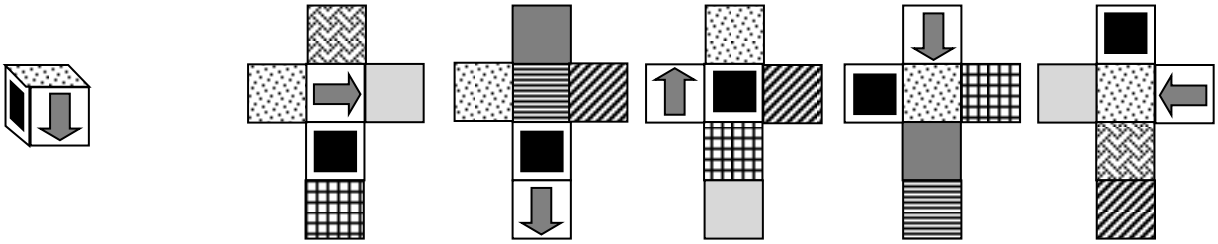

A B C D E

6.

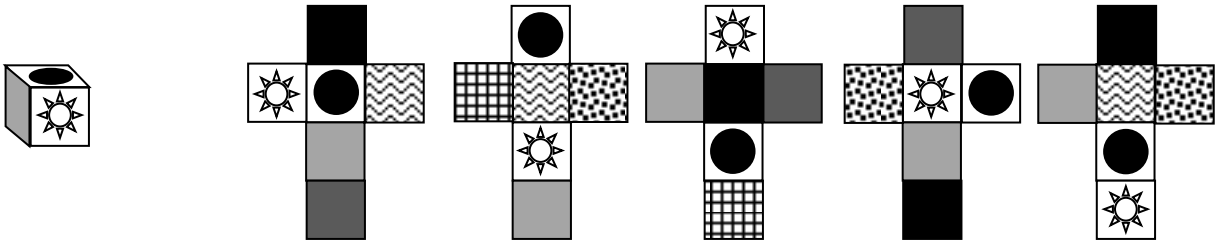

A B C D E

© Flying Start Tuition Ltd 2016

NVR Nets of Cubes – Sample Questions

Answers

You may find it helpful to cut out the nets and fold them up into cubes.

1. C

2. C

3. B

4. C

5. A

6. E

Need more practice? Try our Mocks in a Box - all you need for realistic 11+ mock test practice at home in one handy box!

© Flying Start Tuition Ltd 2016