NVR Plan Views – Sample Questions

Work out which option is a top down or plan view of the 3D shape on the left. Circle your answers.

Example:

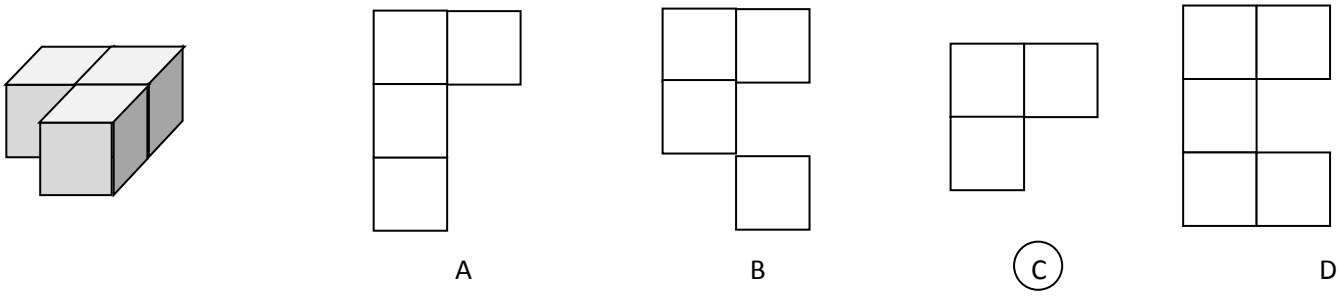

1.

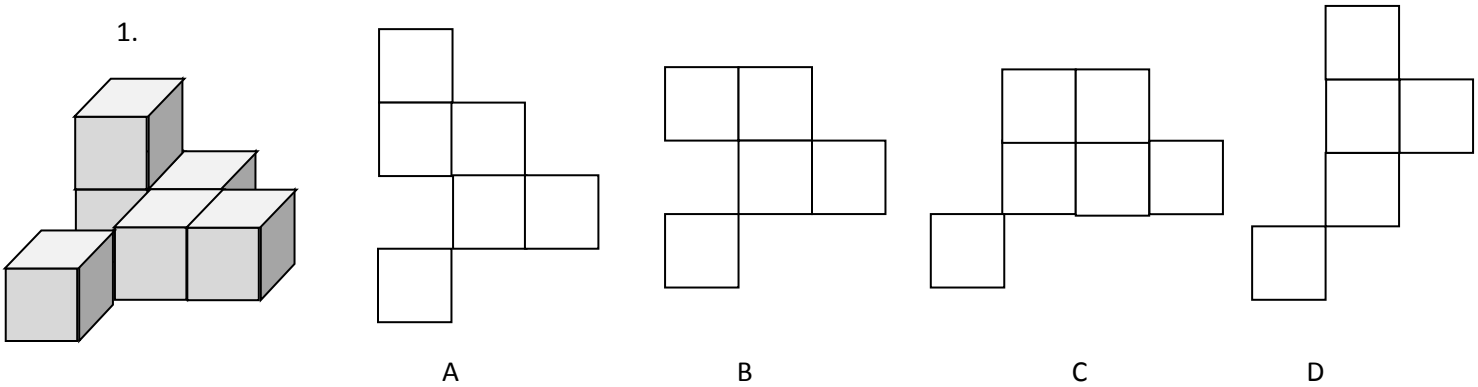

2.

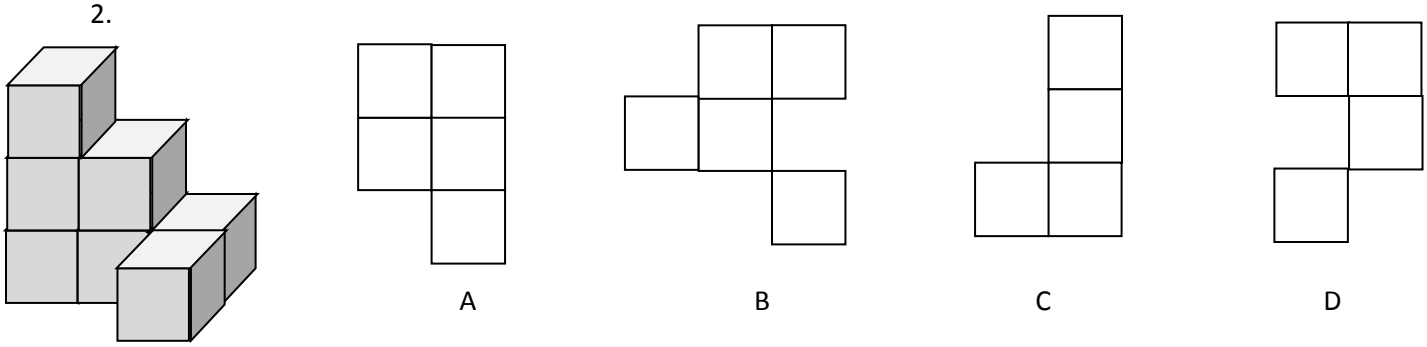

3.

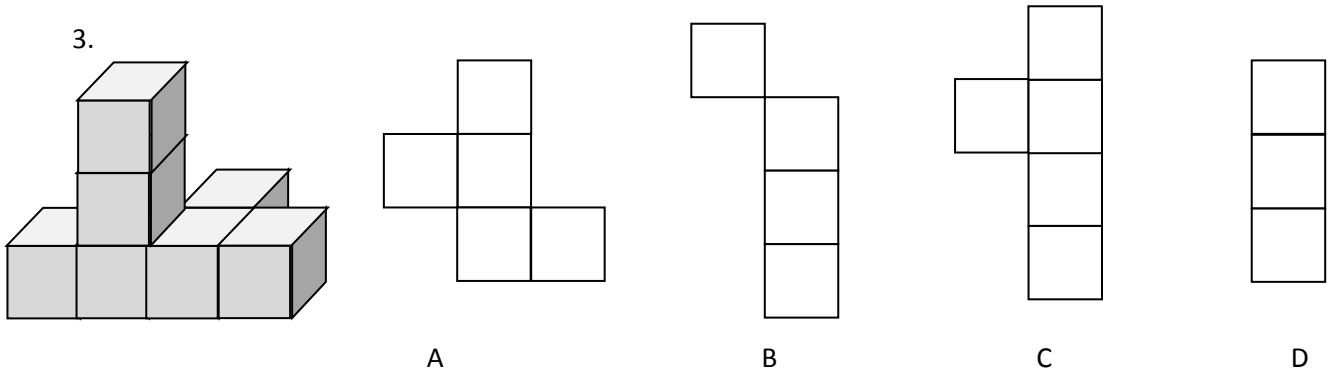

© Flying Start Tuition Ltd 2016

Answers:

1. B
2. C
3. C

Need more practice? Try our Mocks in a Box - all you need for realistic 11+ mock test practice at home in one handy box!

© Flying Start Tuition Ltd 2016